EYFS

DAILY MATHS

03.06.20

COUNTING

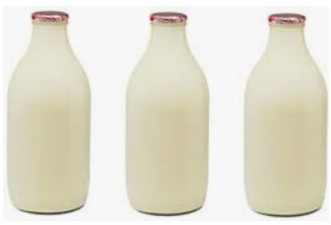	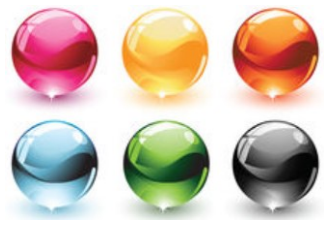	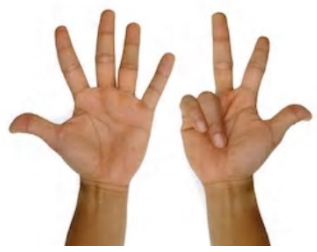	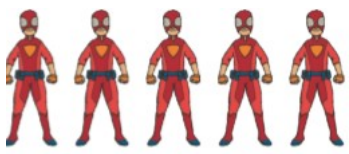	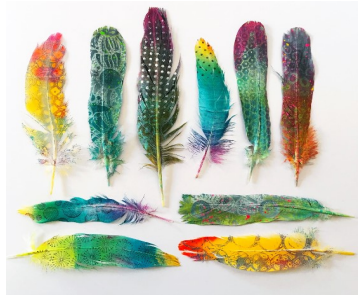
How many?	How many?	How many?	How many?	How many?

CALCULATING

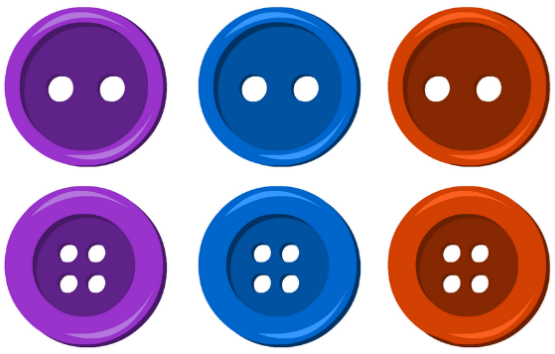

+ 7 =

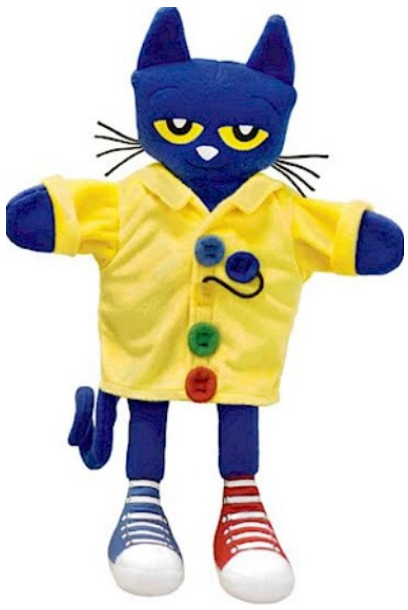

10 +

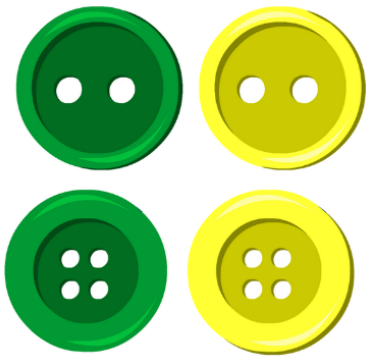

=

10 -

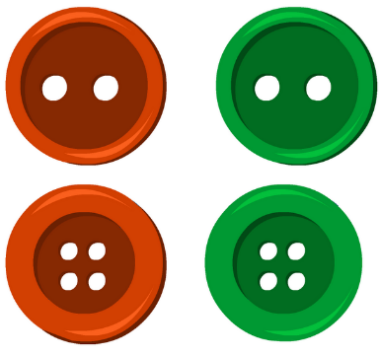

=

POSITIONAL LANGUAGE

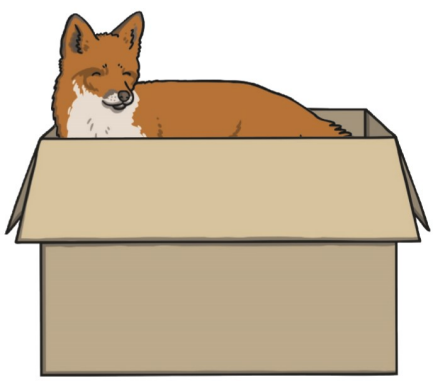

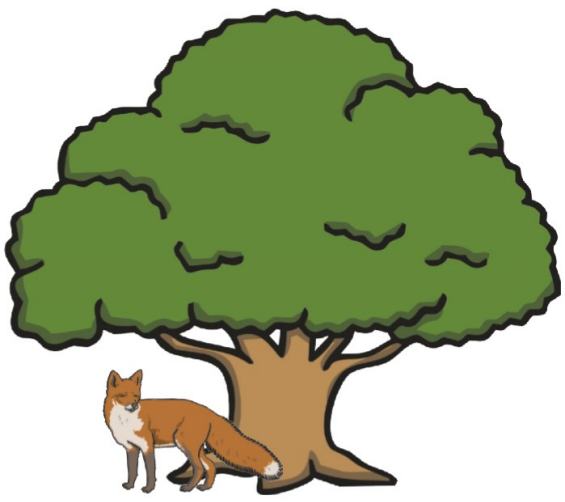

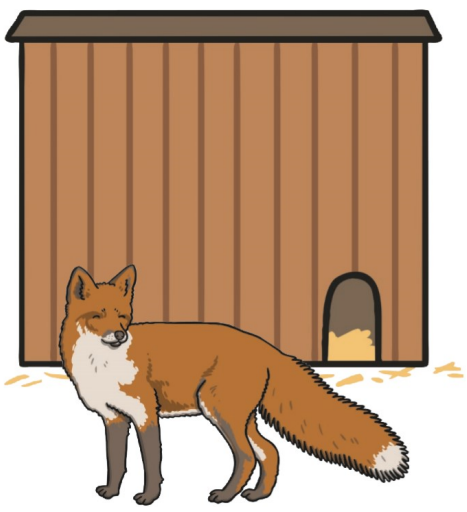

Where is the fox?